Name _____ Date _____ Period _____

Objectives: TEKS 8.11(A)

Describing Producers, Consumers, and Decomposers

Define the following using the textbook: (pg. 500-501)

1. Producer-

2. Decomposer-

3. Consumer-

4. Name the 3 types of consumers-

5. We can see examples of each organism on different types of diagrams used in STAAR. These diagrams can be _____, _____, and _____

6.

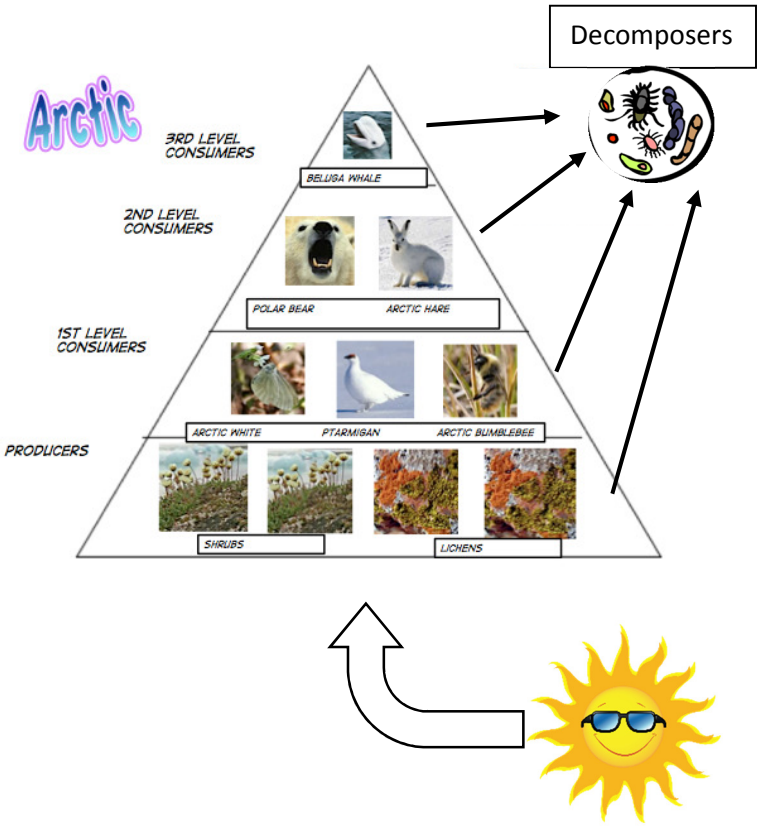

What type of diagram is this one?

7. What is the purpose of this type of diagram?

8. What is the main source of energy?

9. Why are decomposers at every level?

10. Name the producers

11. Name the herbivores

12. Name the omnivores

13. Name the carnivores

Name _____ Date _____ Period _____

This is another example of diagrams used in STAAR questions. Answer the questions below about this diagram

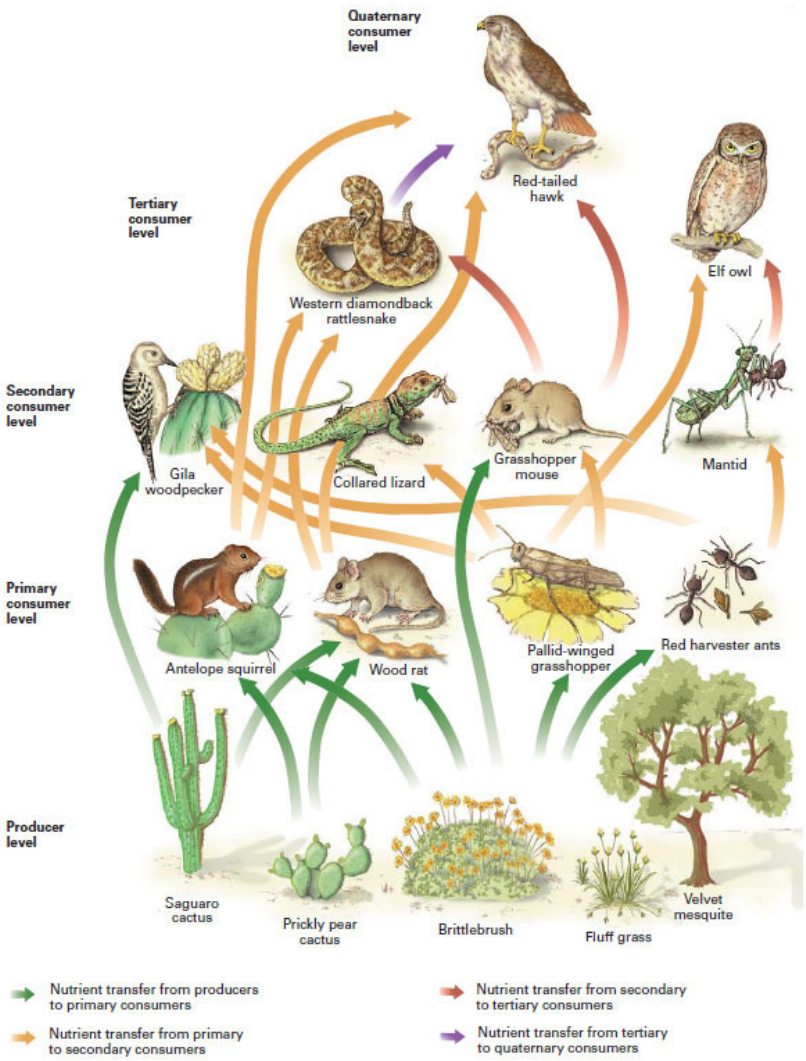

1. What type of diagram is this one?
2. Identify the producers by name
3. Identify 3 consumers (herbivores)
4. Identify 3 consumers (omnivores)
5. Identify 3 consumers (carnivores)

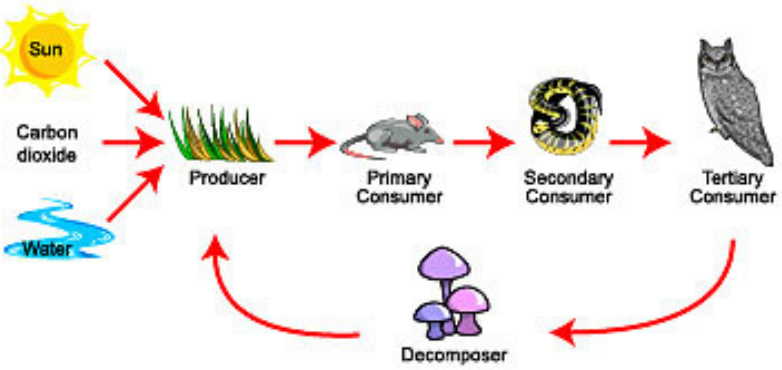

Finally, this is another diagram used in STAAR questions showing producer and consumers

6. What type of diagram is this one?
7. What is the source of energy
8. Identify the producer
9. Identify all the consumers
10. Identify the decomposer