Name _____ **Date** _____ **Period** _____

Net Forces

Answer and record the following information for each diagram below.

A. Calculate and record the net force.

B. Are the forces balanced or unbalanced?

C. How are the forces affecting the motion of the object?

1. 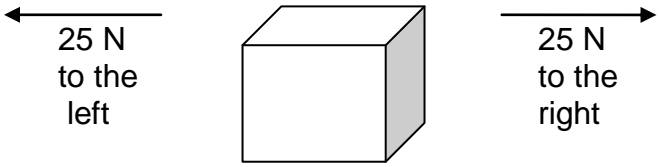

A.

B.

C.

2. 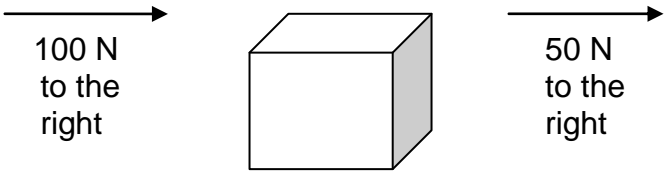

A.

B.

C.

3. 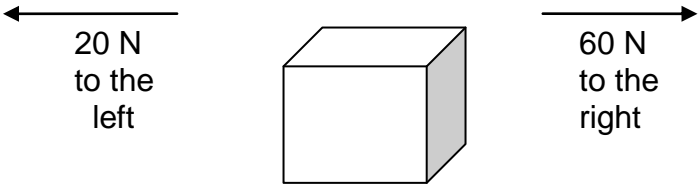

A.

B.

C.

4. How do forces affect objects?